問1. 下の写真は、ノギスの目盛り部分を拡大したものである。
それぞれの目盛りを正確に読み、ノギスの値を答えよ。

①

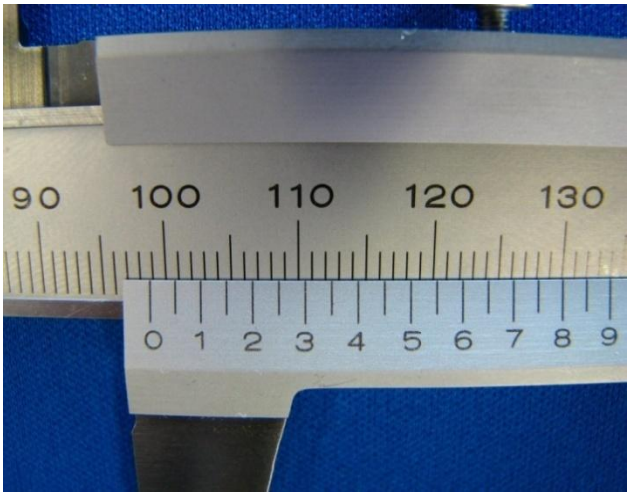

〔 mm 〕

②

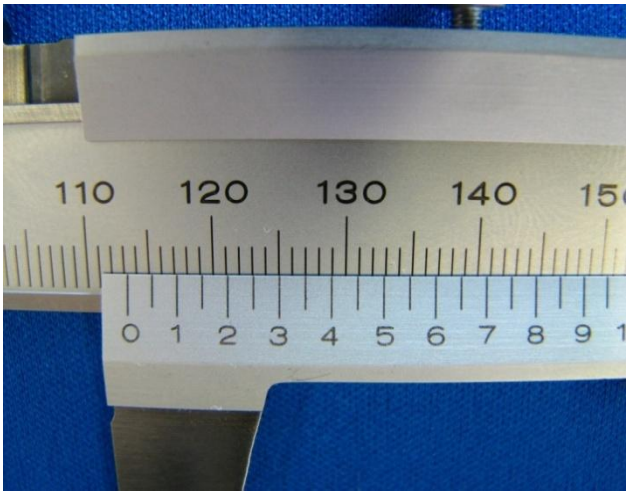

〔 mm 〕

③

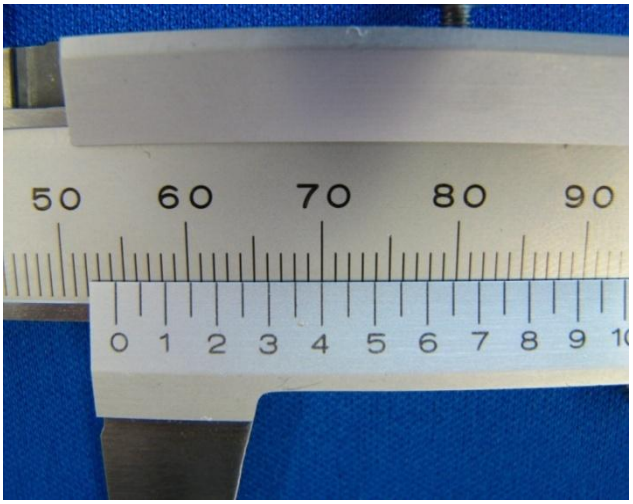

〔 mm 〕

④

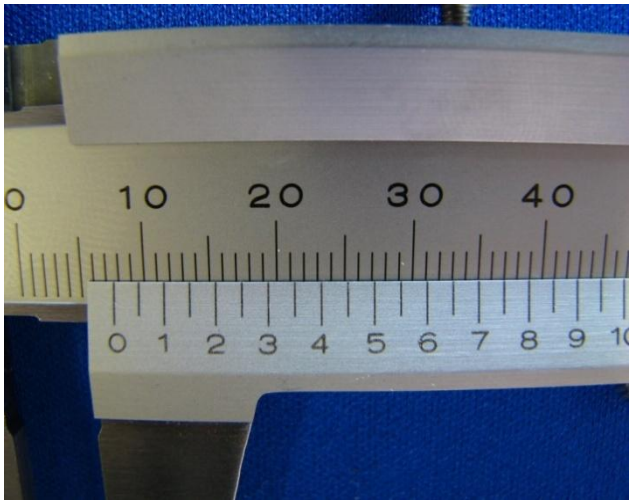

〔 mm 〕

⑤

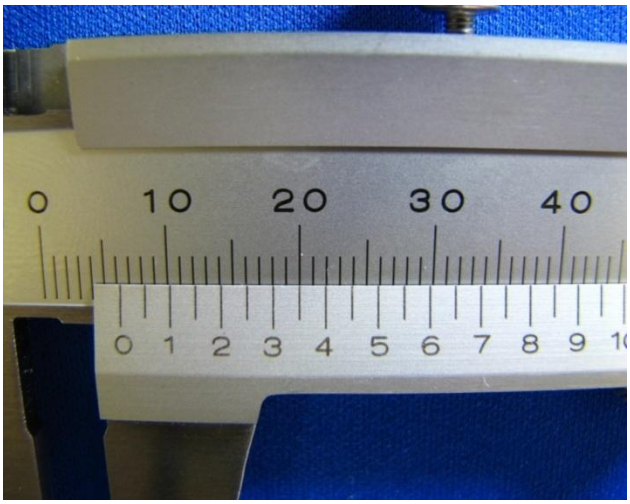

〔 mm 〕

⑥

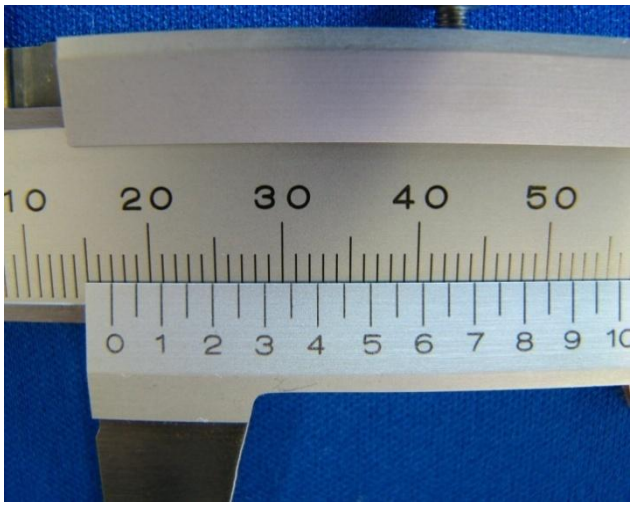

〔 mm 〕

問2. 下の写真は、ノギスの目盛り部分を拡大したものである。
それぞれの目盛りを正確に読み、ノギスの値を答えよ。

①

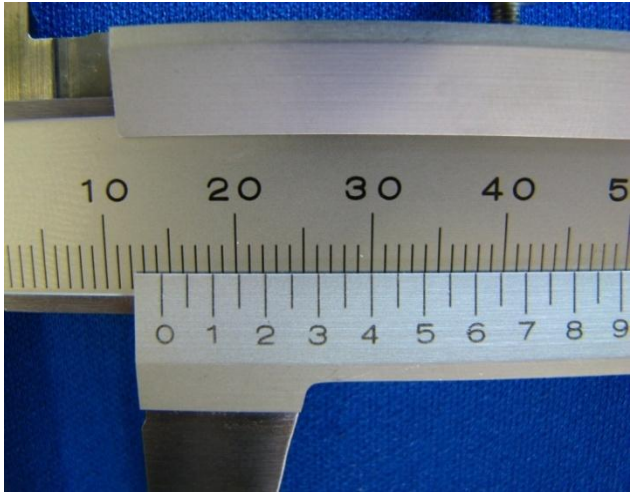

〔 mm 〕

②

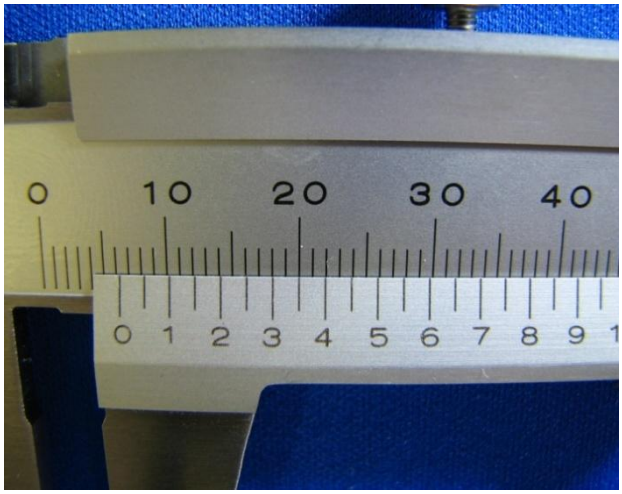

〔 mm 〕

③

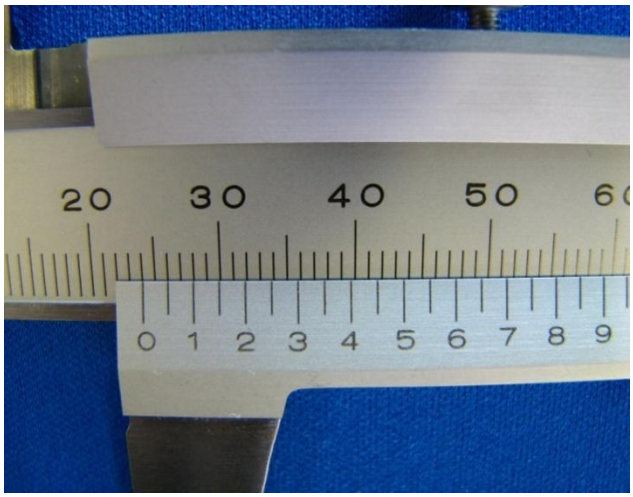

〔 mm 〕

④

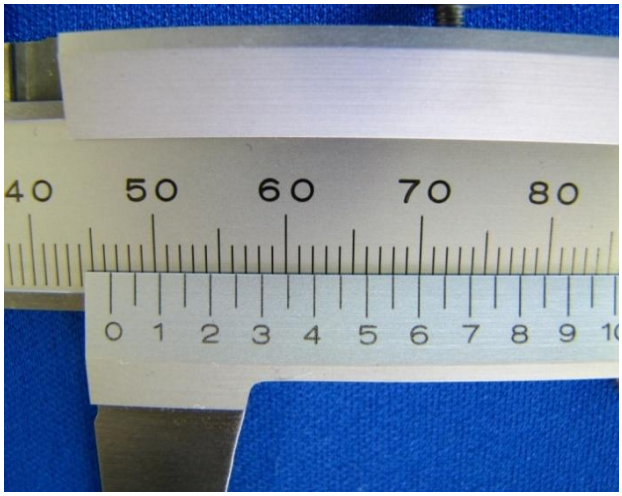

〔 mm 〕

⑤

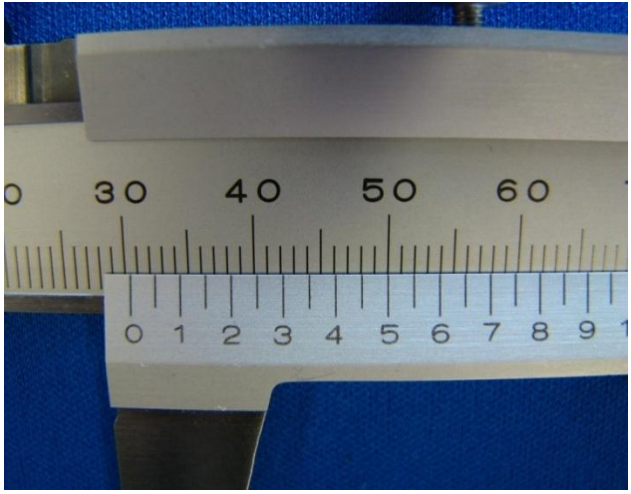

〔 mm 〕

⑥

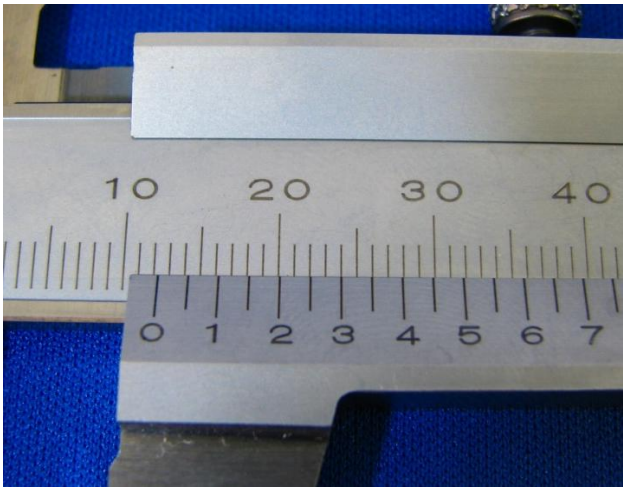

〔 mm 〕